Grade Two Worksheet 1

1. Draw a circle around the correct answer to show the distance between the two white keys.

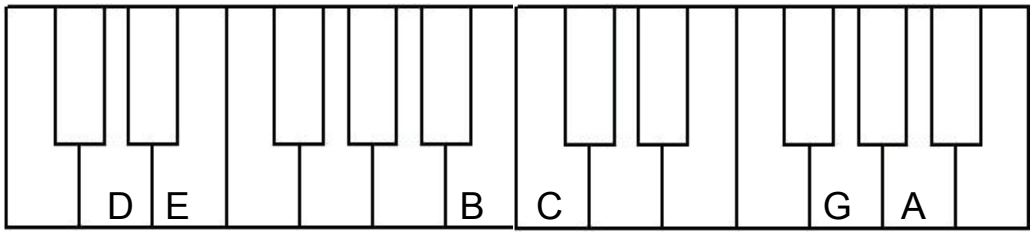

half step whole step half step whole step half step whole step

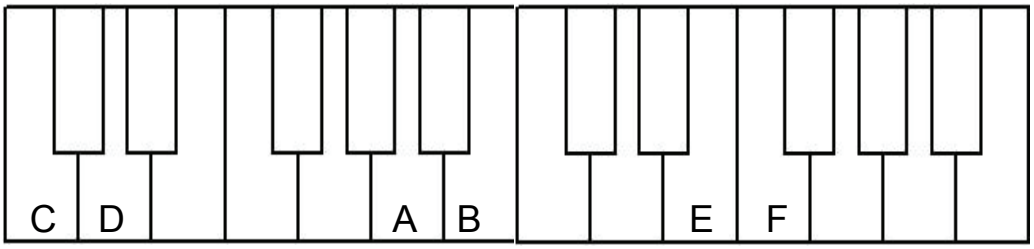

half step whole step half step whole step half step whole step

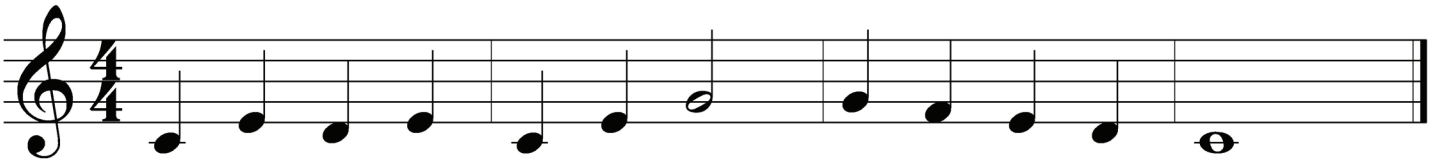

2.

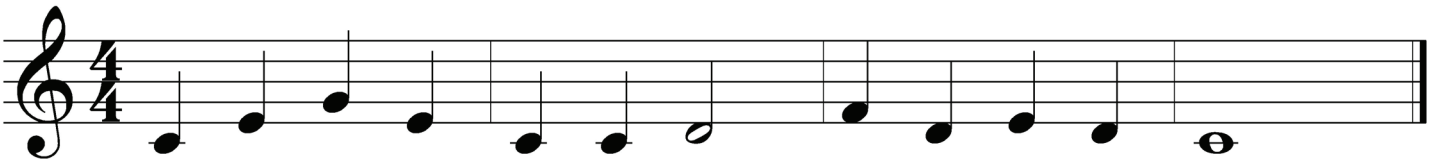

Circle the measure that moves only by 2nds.

3. Circle the measure that moves only by 3rds.

Grade Two Worksheet 2

1. Draw a circle around the correct answer to show the distance between the two white keys.

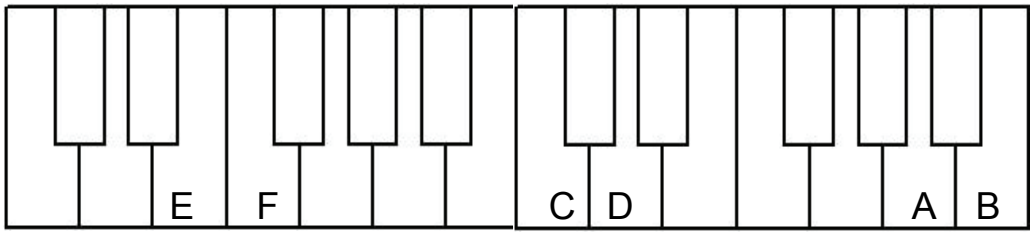

half step whole step half step whole step half step whole step

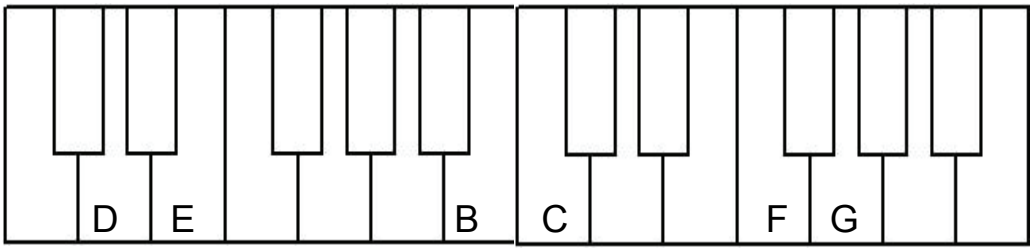

half step whole step half step whole step half step whole step

2.

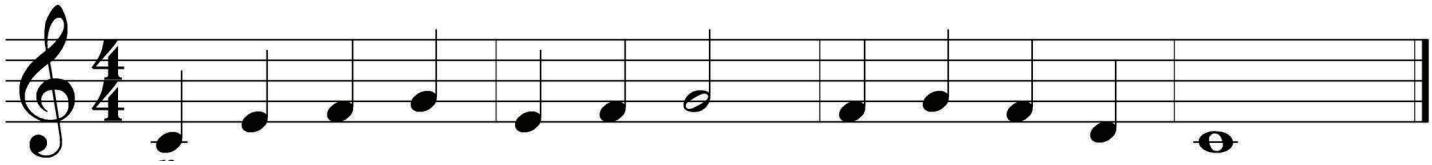

Circle the measure that moves only by 2nds.

3.

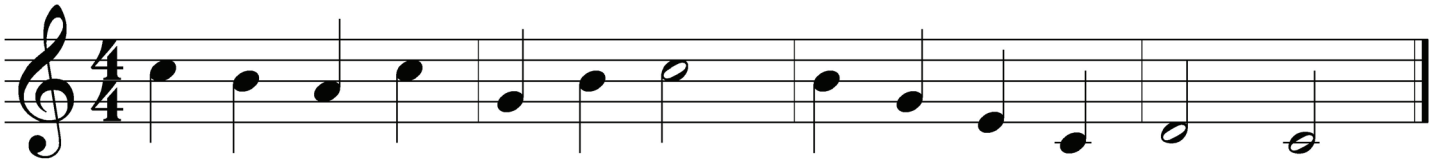

Circle the measure that moves only by 3rds.